AZAAN INTERNATIONAL SCHOOL

Grade - I **Activity Sheet- II** **Subject-MATHS**

Name: _____ **Class:** ____ **Sec:** _____

Chapter No: 2. ADDITION UP TO 10

I. Fill in the blanks.

a. 1 more than 19 is _____.

b. 1 tens and 5 ones make_____.

c. The number name of 18 is _____.

d. The number before 17 is _____

e. 1 less than 10 is _____

II. Solve the following.

a. 3 + 2 = _____ b. 9 + 0 = _____

c. 1 + 5 = _____

III. Count the circles , write the number and find the sum .

a . 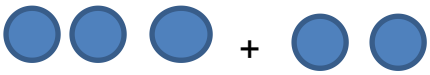 + =

_____ _____ _____

b. 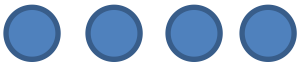 + 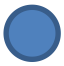 =

_____ _____ _____

c. 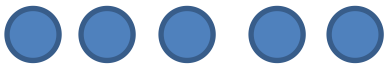 + 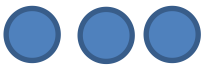 =

_____ _____ _____

IV. Add the following by drawing shapes, slanting lines and dots.

a. There are 4 red flowers and 5 yellow flowers in a basket . How many flowers are there altogether?

b. Ali has 3 apples and 7 mangoes . How many apples and mangoes does he have in all?

V. Add the following by drawing sticks .

a . 2 + 3 + 2 = _____

b . 1 + 4 + 3 = _____

VII.

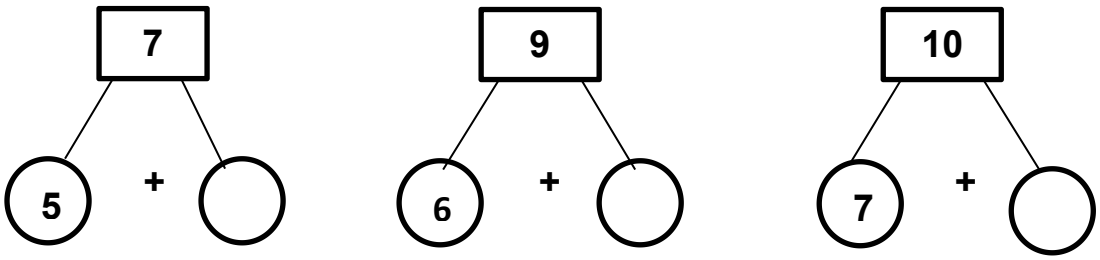

Fill in the missing numbers.

VIII. Add the given numbers on a number strip.

a.6 + 2 = _____

1	2	3	4	5	6	7	8	9	10

b . 5 + 4 = _____

1	2	3	4	5	6	7	8	9	10

c . 2 + 1 + 4 = _____

1	2	3	4	5	6	7	8	9	10

AZAAN INTERNATIONAL SCHOOL

Grade - I **Activity Sheet-III** **Subject-MATHS**

Name: _____**Class:** _____ **Sec:** ___

Chapter No: 3. Subtraction up to 10.

I. Fill in the blanks.

a. The number name of 18 _____.

b. 1 tens and 5 ones is _____.

c. The number before 14 _____.

d. 0 + 7 = _____

e. 10 – 6 = _____

II. Solve the following.

a. 5 – 1 = _____ b. 9 – 3 = _____

c. 0 – 5 = _____ d. 8 - 4 = _____

III. Count the smiles, write the number and find the difference.

a. 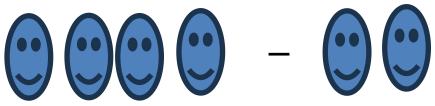 – =

_____ _____ _____

b. 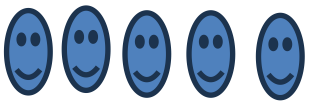 – 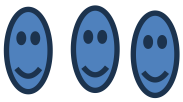

_____ _____ = _____

c. 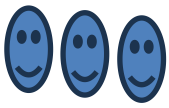 – 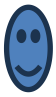 =

_____ _____ _____

IV. Solve the following word problems.

a.

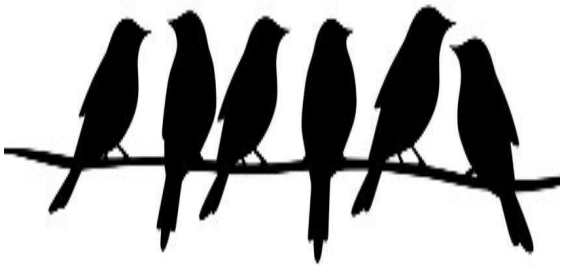

Tom saw 6 birds sitting on a single branch.

2 birds flew away. How many birds are there now?

_____birds.

b.

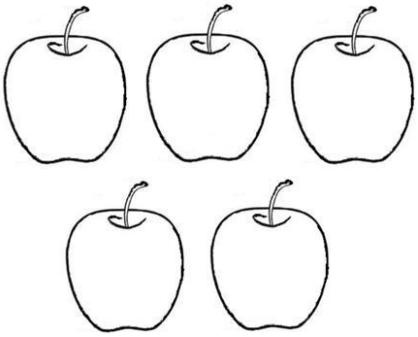

Dia has 5 apples. She ate 2 apples.

How many apples are left with her now?

_____apples.

VI. Subtract the given numbers on a number strip.

a. 7– 3 = _____

1	2	3	4	5	6	7	8	9	10

b. 5 – 4 = _____

1	2	3	4	5	6	7	8	9	10

c. 10 – 8 = _____

1	2	3	4	5	6	7	8	9	10

VII. Subtract the following by drawing sticks.

a. 10 – 6 = _____

b. 8 – 3 = _____

c. 9 – 3 = _____

AZAAN INTERNATIONAL SCHOOL

Grade - I **Activity Sheet- I** **Subject-MATHS**

Name: _____ **Class:** ____ **Sec:** _____

Chapter No: 1. NUMBERS UP TO 20

I.

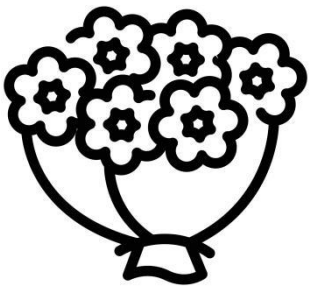

Count the number of flowers present in the bouquet and write the number in the box given below.

II.

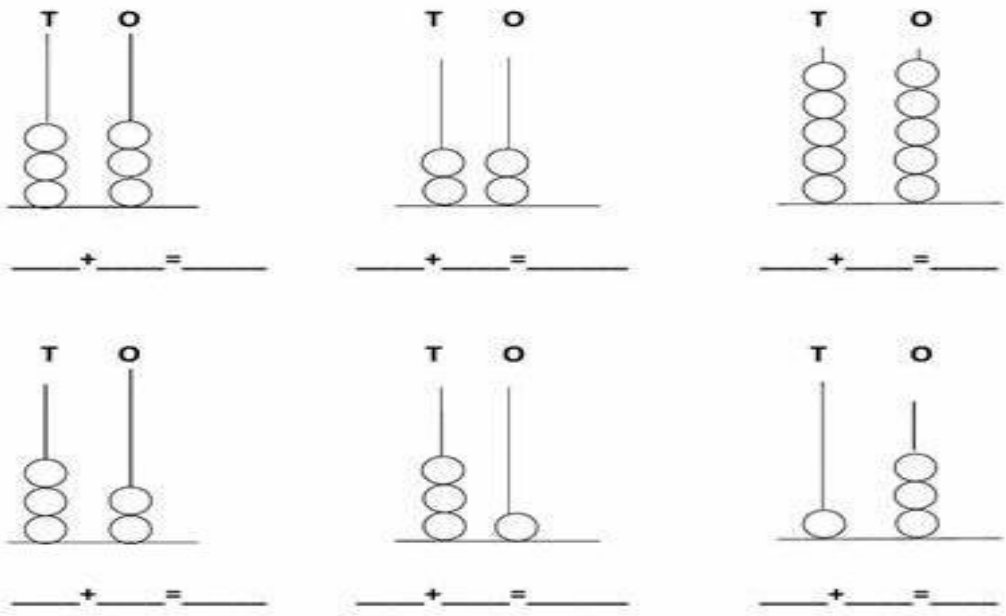

Count in tens and ones, write the number.

III. Fill in the number of tens and ones.

a . 12 = _____ tens and ____ ones

b. 20 = _____ tens and _____ ones

c. 9 = _____ tens and ____ ones

d. 18 = ____ tens and _____ ones

IV . A. Circle the smallest number.

a. 18 14 6

b. 20 15 10

B . Circle the biggest number.

a. 13 3 10

b. 5 19 12

C. Arrange in increasing order and decreasing order.

12 14 8 16 20

I.O ->_____

D.O->_____

V. Write the number names for the following numbers.

11- _____

12-_____

13- _____

14- _____

15- _____

16- _____

17- _____

18- _____

19-_____

20- _____

VI. What comes before, after and in between?

a. _____ 17

b. 14 _____

c. _____10

d. 19 _____ 21

e. 19 _____

f. 10 _____12.

VII . Match the ordinal numbers with their names .

7th	•	•	first
10th	•	•	eighth
6th	•	•	third
3rd	•	•	seventh
1st	•	•	tenth
8th	•	•	sixth